USN | | | | | | | | | |

NCET Lib & Inf Centre Bangalore

06CS32

Third Semester B.E. Degree Examination, May/June 2010
Electronic Circuits

Time: 3 hrs. Max. Marks:100

Note: ***Answer any FIVE full questions, selecting at least TWO questions from each part.***

PART – A

1 a. Explain positive clipper and negative clipper, with necessary diagrams. **(08 Marks)**

b.

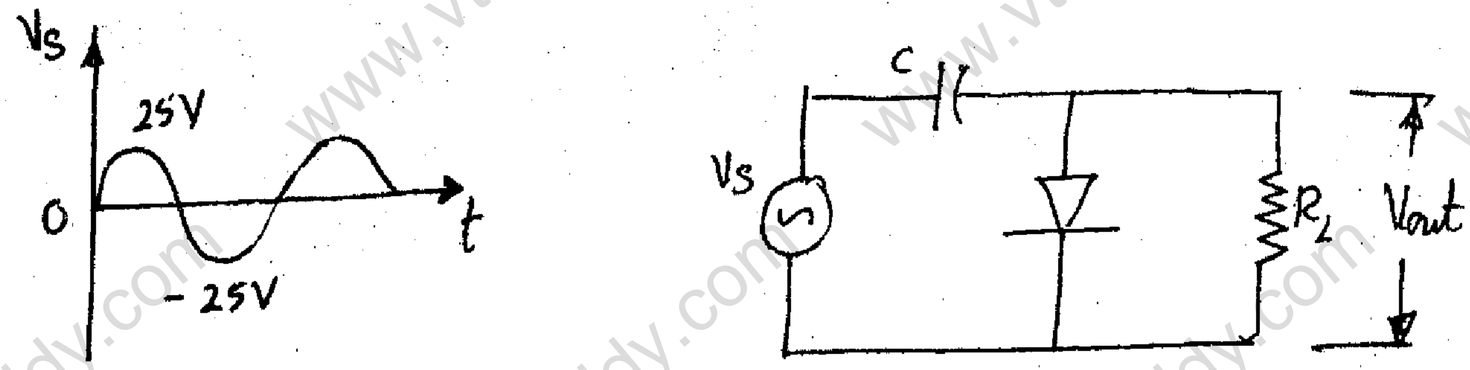

Fig. Q1(b)

For the circuit shown in, Fig. Q1(b) :
i) Sketch the output voltage waveform ii) What is the maximum positive output voltage?
iii) What is the maximum negative output voltage? **(06 Marks)**

c. Explain SCHOTTKY DIODE construction and its application. **(06 Marks)**

2 a. Explain with a neat circuit diagram, voltage divider bias amplifier by mentioning the importance of bypass capacitor. **(06 Marks)**

b. Obtain the graphical determination of AC emitter resistance of diode. **(06 Marks)**

c.

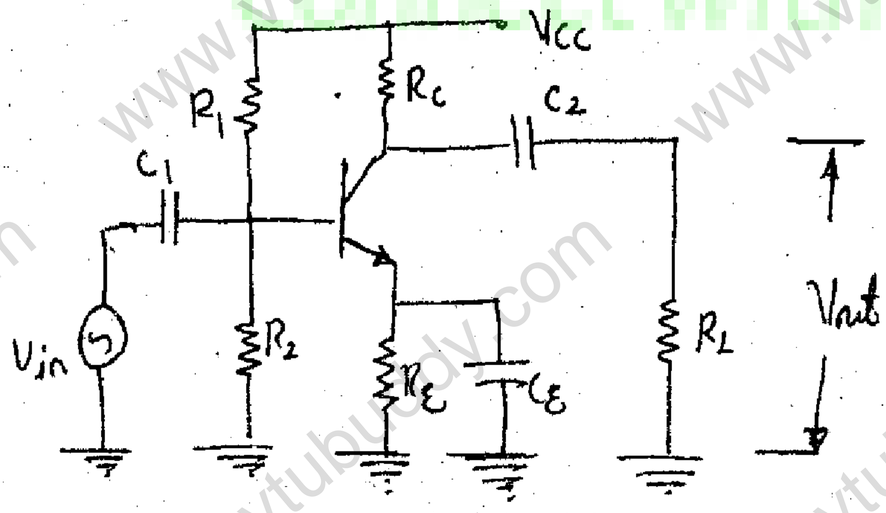

Fig. Q2(c)

Draw the DC and AC equivalent circuits of voltage divider bias amplifier shown in Fig. Q2(c). **(08 Marks)**

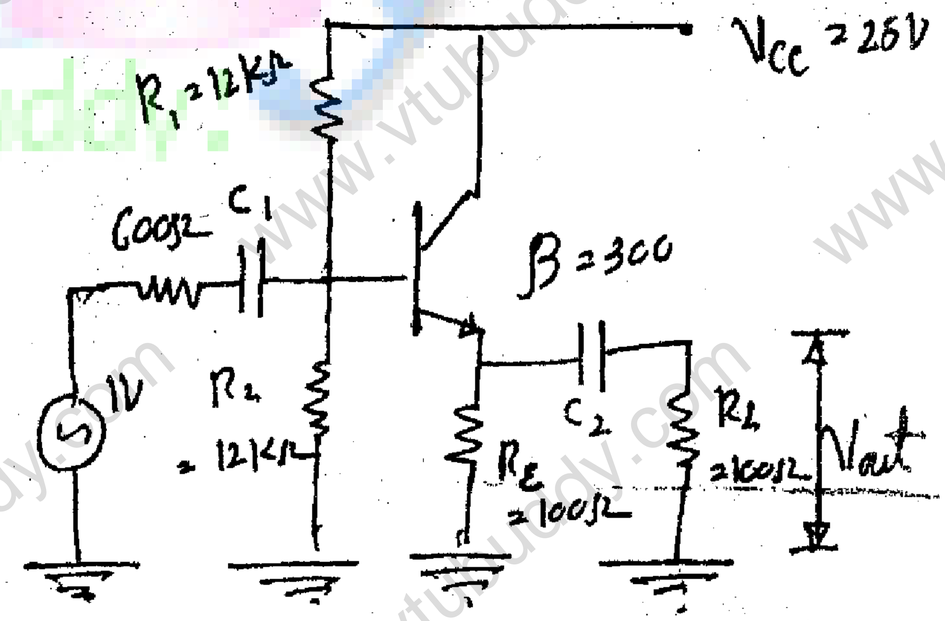

Fig. Q3(c)

3 a. Obtain the expression for voltage gain of single stage CE voltage-divider bias amplifier using π-model. **(08 Marks)**

b. Discuss trouble shooting of DC and AC circuits in voltage amplifier. **(06 Marks)**

c. For the circuit shown in, Fig. Q3(c), calculate the voltage of output impedance. **(06 Marks)**

4 a. Explain power gain interms of voltage and current gain in power amplifier. **(06 Marks)**

b. Show that the maximum efficiency of transformer coupled class A power amplifier is 50%. **(08 Marks)**

c. In a class C power amplifier V_{CC} = 30 V; R_L = 10 k Ω current drain I_{dc} = 0.4 mA peak–to–peak output voltage $V_{out(p-p)}$ = 30 V. Calculate i) DC input power ii) AC input power iii) Efficiency. **(06 Marks)**

Important Note : 1. On completing your answers, compulsorily draw diagonal cross lines on the remaining blank pages.
2. Any revealing of identification, appeal to evaluator and /or equations written eg, 42+8 = 50, will be treated as malpractice.

www.vtubuddy.com

PART – B

5 a. Explain the principle of operation and structure of n-channel depletion mode MOSFET, with a neat sketch. **(06 Marks)**

b. Discuss CMOS inverter with a neat circuit diagram, along with the transfer characteristics. **(06 Marks)**

c. Obtain the equation for voltage gain of common-source D-MOSFET amplifier. **(08 Marks)**

6 a. Explain the frequency response of a typical AC amplifier, mentioning the importance of cut-off frequency. **(08 Marks)**

b. Obtain the formula for decibel power gain and decibel voltage gain. **(04 Marks)**

c.

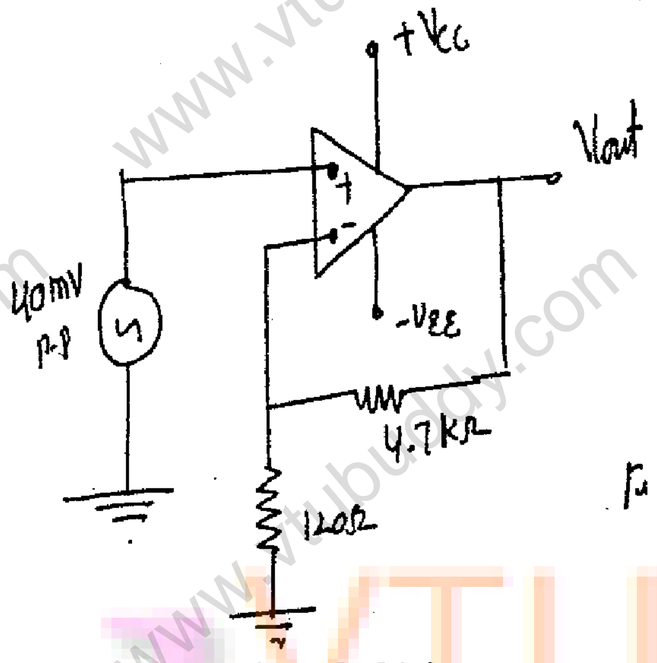

Fig. Q6(c)

For the circuit shown in Fig. Q6(c). Calculate :
i) The feedback fraction ii) The ideal cloud leep voltage gain iii) The exact-cloud leep voltage gain iv) The percentage error between ideal and exact valves of the closed leep voltage gain. Assume the open leep voltage gain of op. amp as 10^5. **(08 Marks)**

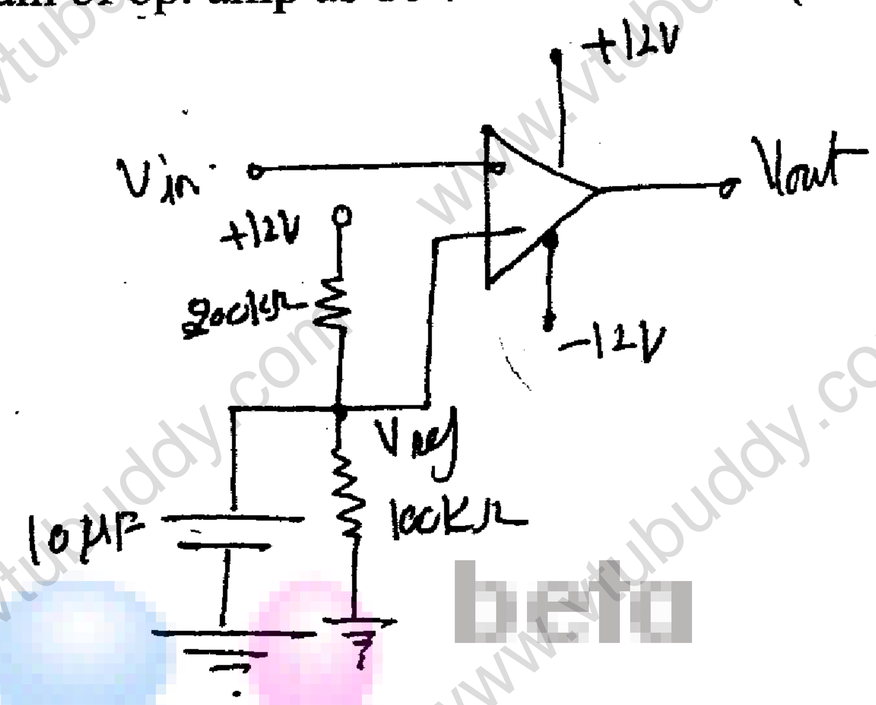

Fig. Q7(b)

7 a. Explain the functional block diagram, of 555 timers. **(08 Marks)**

b. The input voltage to the circuit shown in, Fig. Q7(b) is a sine wave of peak value 8V.
i) Calculate the trip point or threshold ii) Calculate the cut-off frequency of the bypass circuit iii) Sketch the output waveform and determine its duty circle. **(08 Marks)**

c. Explain how Schmitt trigger can be used to convert a periodic sine wave to a rectangular wave. **(04 Marks)**

8 a. Explain the various characteristics on which a power supply depends, with respect to quality and suitability : **(04 Marks)**

b.

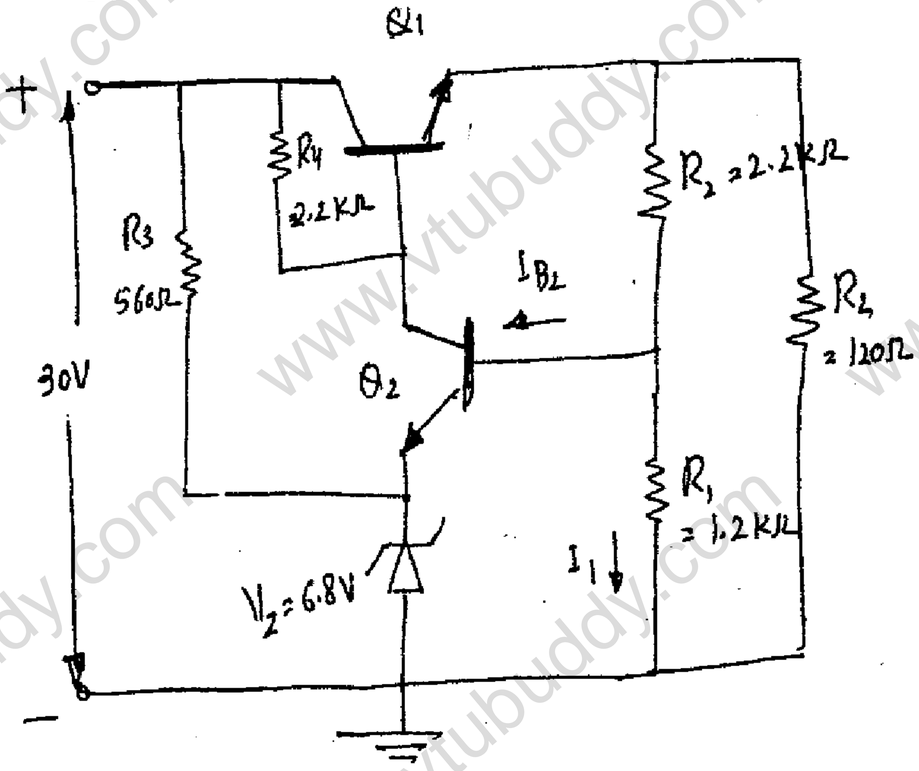

Fig. Q8(b)

Calculate the output voltage for the circuit shown below in the Fig Q8(b) : **(08 Marks)**

c. Explain with a circuit diagram, unregulated DC to DC converter using power BJTs. **(08 Marks)**

* * * * *